Unit 5, Lesson 15

Native American Land Over Time

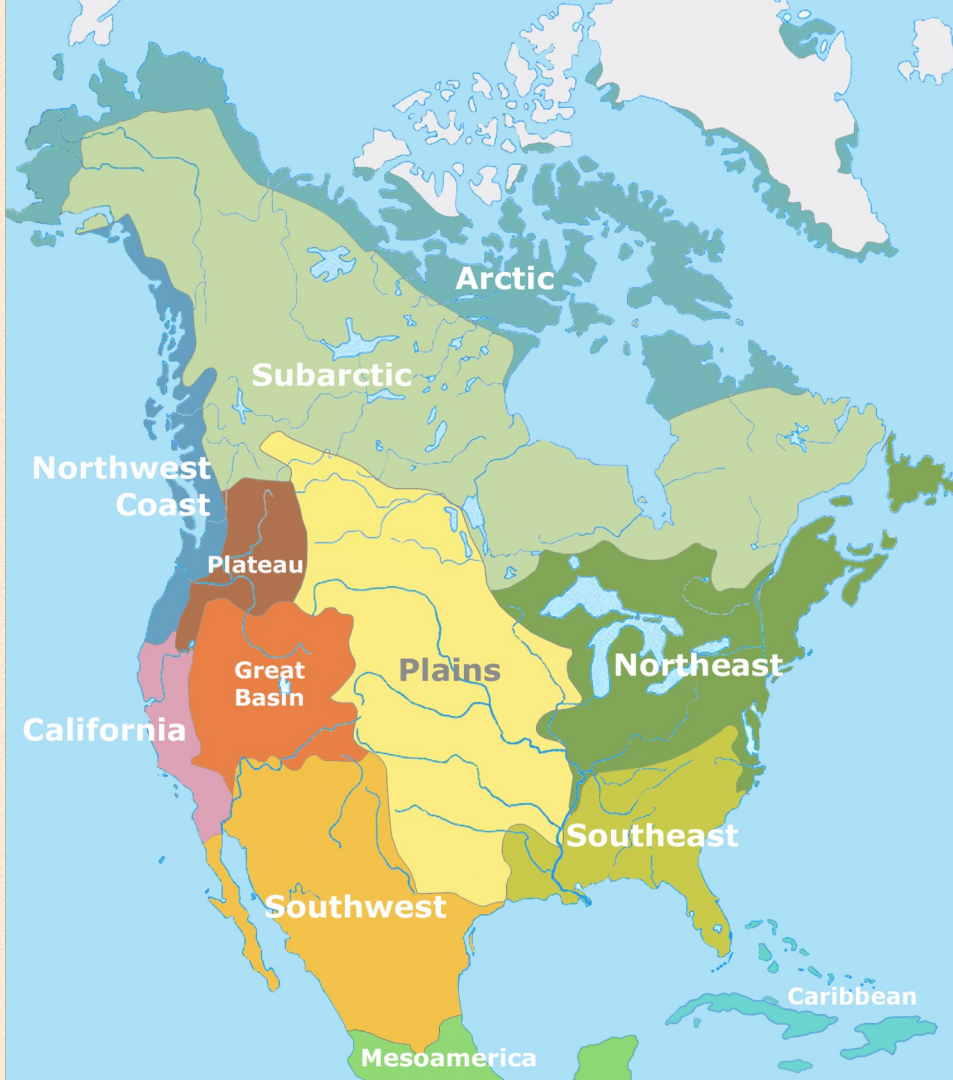

Map Showing Areas Where Native Americans Lived before Columbus and Europeans Arrived

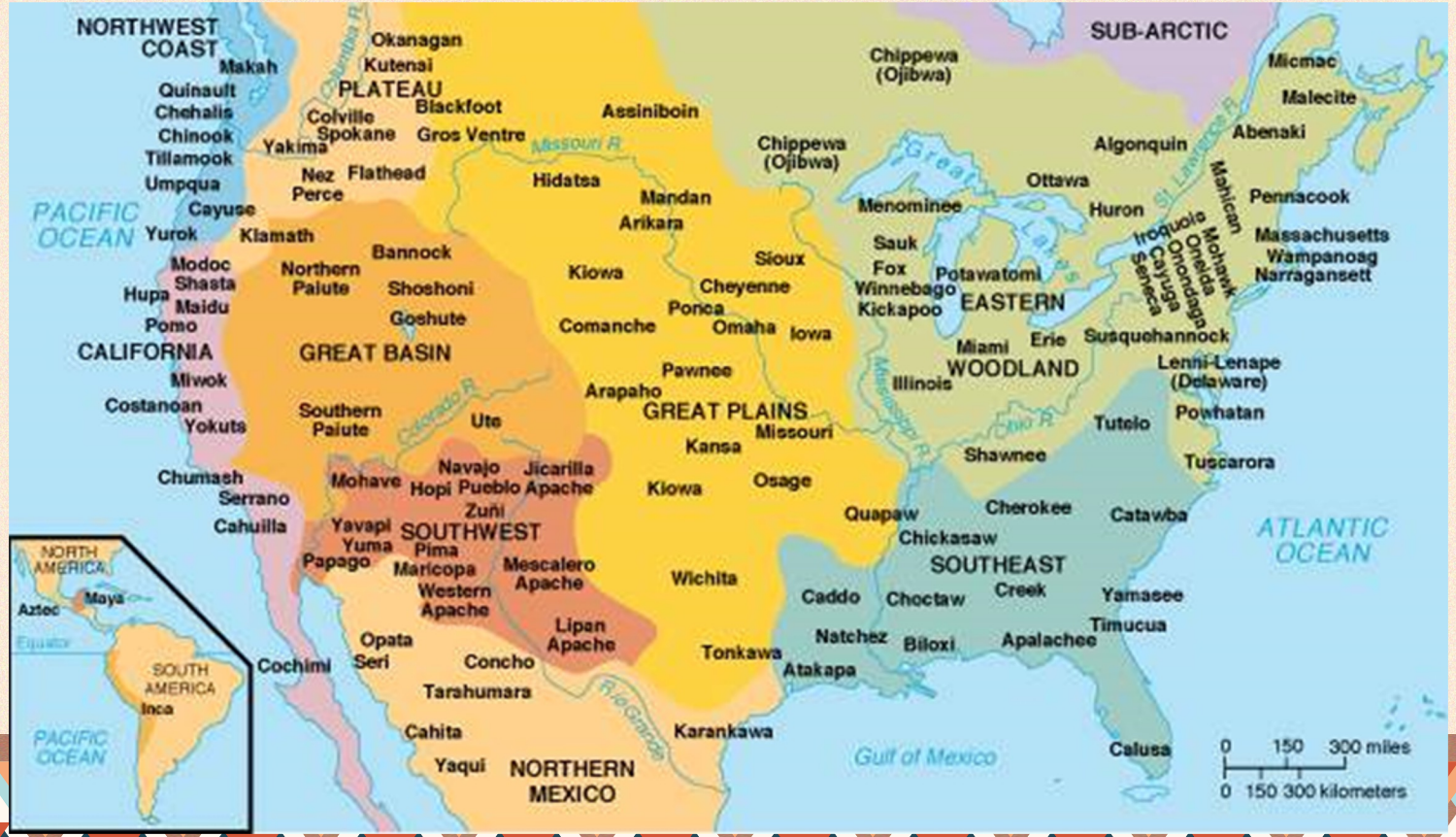

Indigenous People

Resource 2: Create a Timeline Showing the Settlement of English Colonies by Date

Directions: The names of the 13 Original English Colonies appear in alphabetical order below with the year in which each colony was settled. Fill in the chart below with the year in which each colony was settled, the name of the colony, and the name of Indigenous group(s) that lost control of that territory.

Connecticut: 1636	Massachusetts: 1620	North Carolina: 1663	Virginia: 1607
Delaware: 1638	New Hampshire: 1623	Pennsylvania: 1681	
Georgia: 1732	New York: 1664	Rhode Island: 1636	
Maryland: 1632-1634	New Jersey: 1665	South Carolina: 1663	

Year	Name of English Colony Settled	Native American Group or Groups Losing Their Lands (see Resource 1 and 3)
1607	Virginia	

Fill in the first two columns of the timeline with the date of settlement and the name of the English colony.

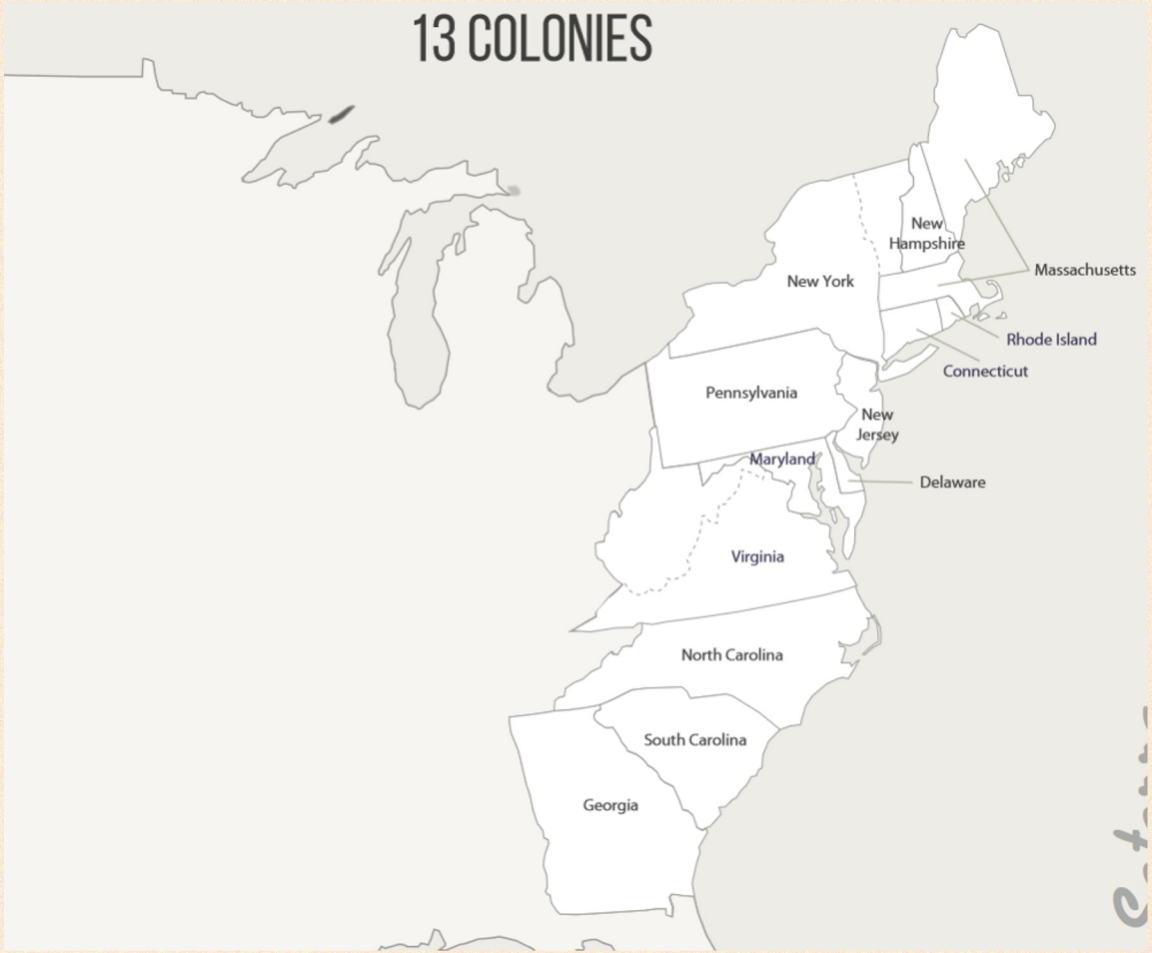

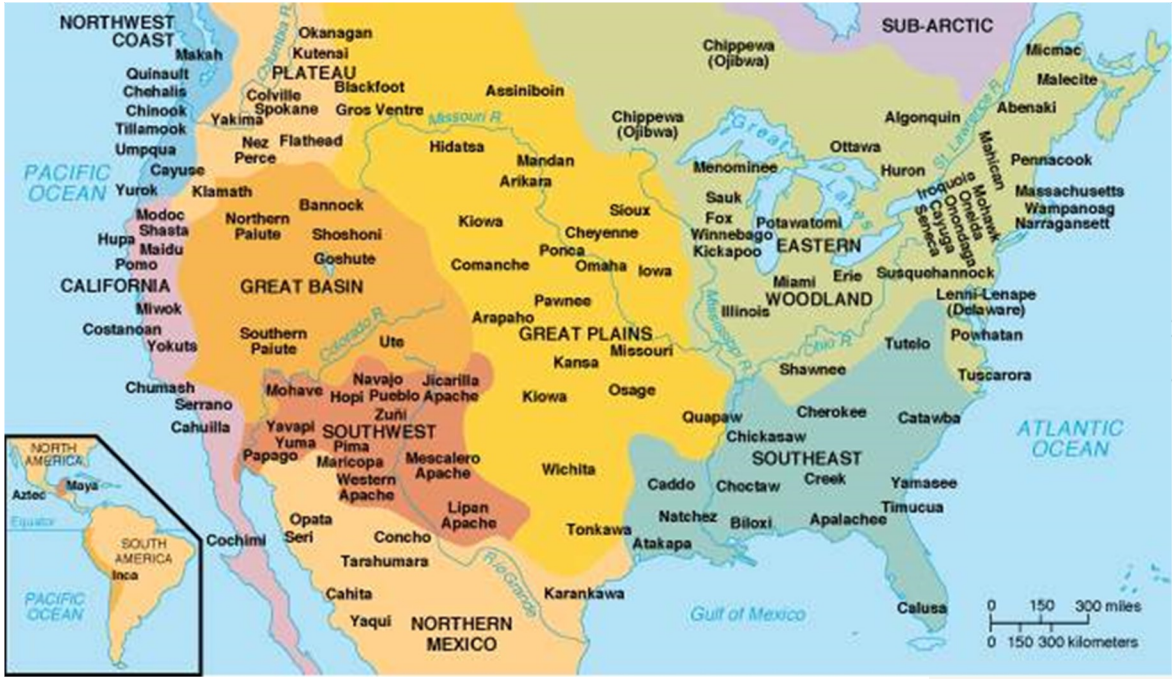

Compare the location of each colony to the where indigenous groups lived before the arrival of Europeans.

Fill in the third column on Resource 2.

NORTHWEST COAST
Makah
Quinault
Chehalis
Chinook
Tillamook
Umpqua
Cayuse
Yurok
Klamath
Modoc
Shasta
Hupa
Maidu
Pomo
CALIFORNIA
Miwok
Costanoan
Yokuts
Chumash
Serrano
Cahuilla
PACIFIC OCEAN
Okanagan
Kutenai
PLATEAU
Colville
Spokane
Yakima
Nez Perce
Flathead
Blackfoot
Gros Ventre
Bannock
Northern Paiute
Shoshoni
Goshute
GREAT BASIN
Southern Paiute
Ute
Mohave
Navajo
Hopi
Pueblo
Jicarilla Apache
Zuñi
Yavapi
Yuma
Pima
Papago
Maricopa
SOUTHWEST
Mescalero Apache
Western Apache
Lipan Apache
Opata
Seri
Cochimi
Concho
Tarahumara
Cahita
Yaqui
NORTHERN MEXICO
Assiniboin
Hidatsa
Mandan
Arikara
Kiowa
Sioux
Cheyenne
Ponca
Comanche
Omaha
Iowa
Pawnee
Arapaho
GREAT PLAINS
Missouri
Kansa
Kiowa
Osage
Wichita
Tonkawa
Karankawa
Chippewa (Ojibwa)
Chippewa (Ojibwa)
Menominee
Sauk
Fox
Winnebago
Kickapoo
Potawatomi
EASTERN
WOODLAND
Miami
Illinois
Erie
Ottawa
Huron
Algonquin
Iroquois
Mohawk
Oneida
Onondaga
Cayuga
Seneca
Mahican
Susquehannock
Lenni-Lenape (Delaware)
Shawnee
Tutelo
Powhatan
Tuscarora
Quapaw
Cherokee
Catawba
Chickasaw
SOUTHEAST
Caddo
Choctaw
Creek
Yamasee
Timucua
Natchez
Biloxi
Apalachee
Atakapa
Calusa
SUB-ARCTIC
Micmac
Malecite
Abenaki
Pennacook
Massachusetts
Wampanoag
Narragansett
ATLANTIC OCEAN
Gulf of Mexico
0 150 300 miles
0 150 300 kilometers
NORTH AMERICA
Aztec
Maya
Equator
SOUTH AMERICA
Inca
PACIFIC OCEAN

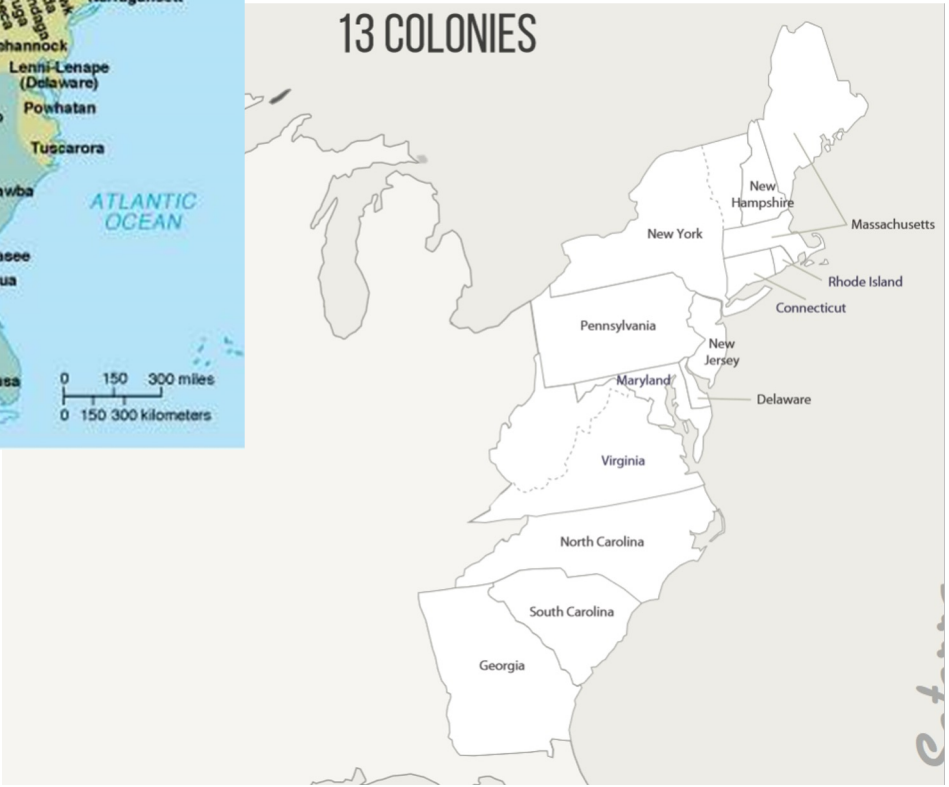
13 COLONIES
New Hampshire
Massachusetts
New York
Rhode Island
Connecticut
Pennsylvania
New Jersey
Maryland
Delaware
Virginia
North Carolina
South Carolina
Georgia

Resource 2: Create a Timeline Showing the Settlement of English Colonies by Date

Directions: The names of the 13 Original English Colonies appear in alphabetical order below with the year in which each colony was settled. Fill in the chart below with the year in which each colony was settled, the name of the colony, and the name of Indigenous group(s) that lost control of that territory.

Connecticut: 1636	Massachusetts: 1620	North Carolina: 1663	Virginia: 1607
Delaware: 1638	New Hampshire: 1623	Pennsylvania: 1681	
Georgia: 1732	New York: 1664	Rhode Island: 1636	
Maryland: 1632-1634	New Jersey: 1665	South Carolina: 1663	

Year	Name of English Colony Settled	Native American Group or Groups Losing Their Lands (see Resource 1 and 3)
1607	Virginia	Powhatan, Tuscarora

Arrange the maps in chronological order.

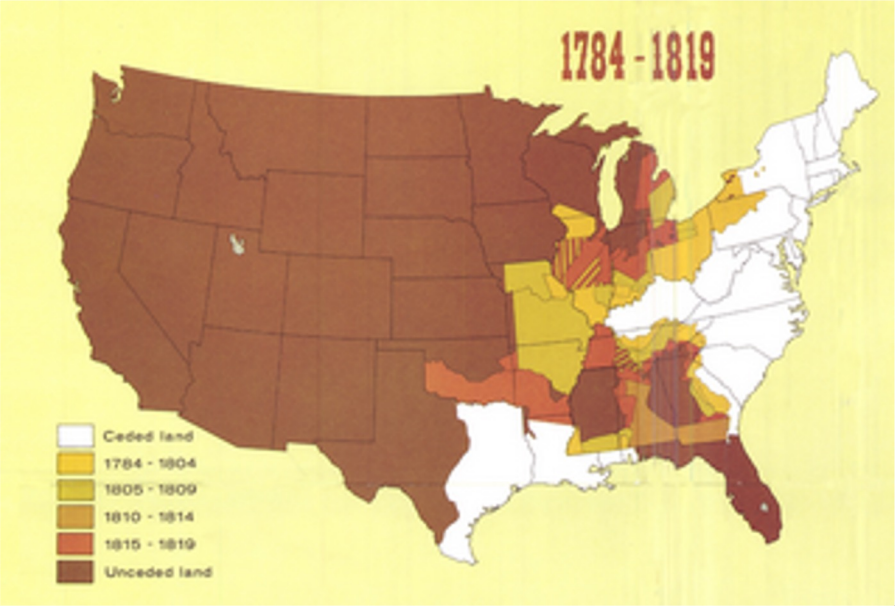
1784 - 1819
Ceded land
1784 - 1804
1805 - 1809
1810 - 1814
1815 - 1819
Unceded land

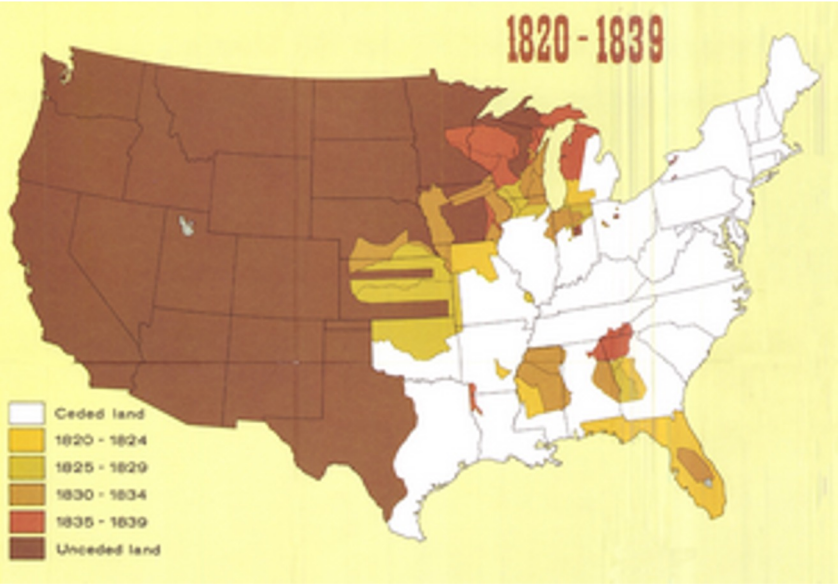
1820 - 1839
Ceded land
1820 - 1824
1825 - 1829
1830 - 1834
1835 - 1839
Unceded land

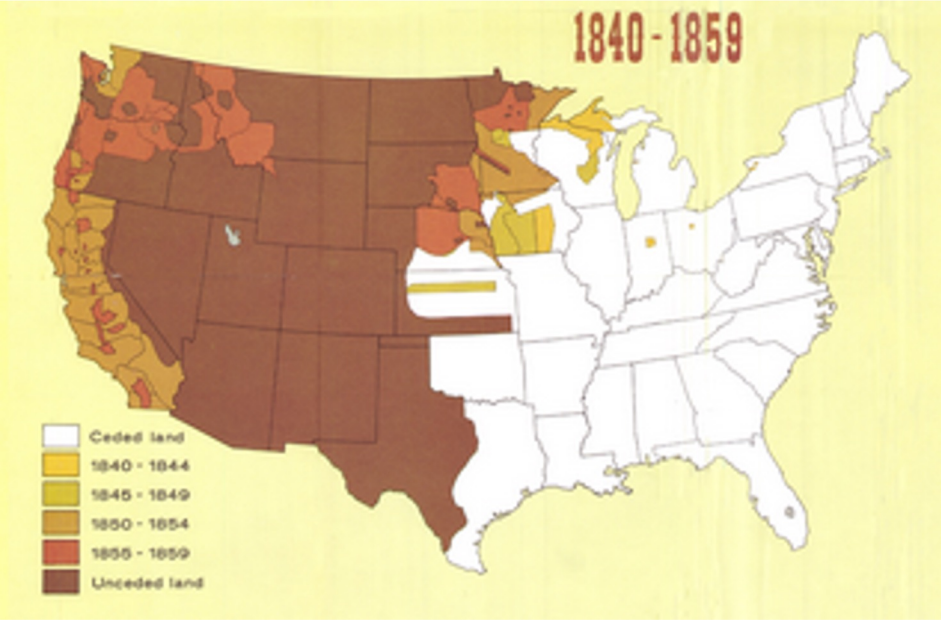
1840 - 1859
Ceded land
1840 - 1844
1845 - 1849
1850 - 1854
1855 - 1859
Unceded land

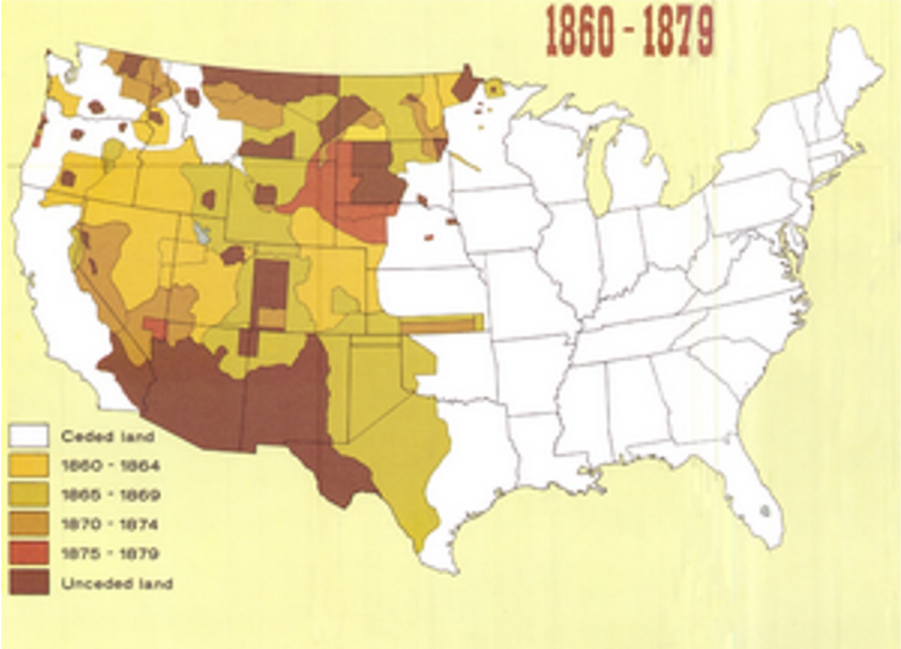
1860 - 1879
Ceded land
1860 - 1864
1865 - 1869
1870 - 1874
1875 - 1879
Unceded land

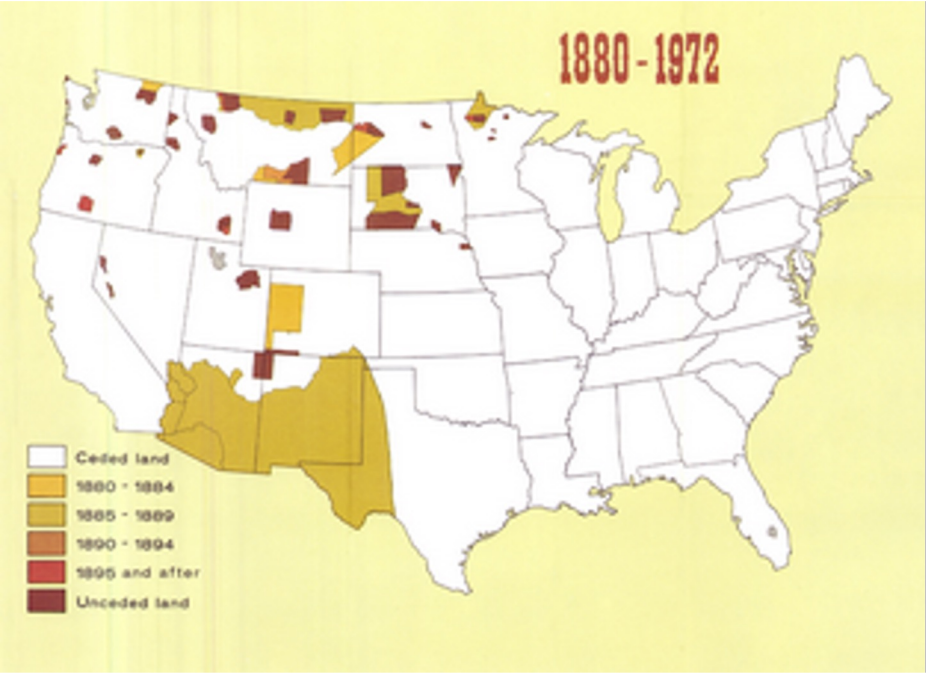
1880 - 1972
Ceded land
1880 - 1884
1885 - 1889
1890 - 1894
1895 and after
Unceded land

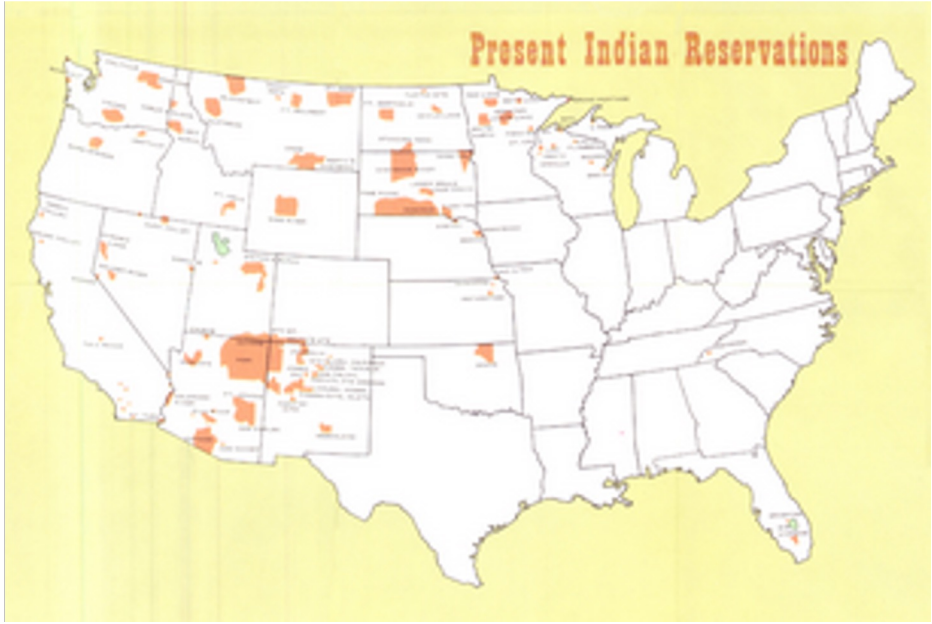
Present Indian Reservations

- How did control of the land that became the United States change over time?

Checks for Understanding

1. **Which of the following best describes how the land controlled by Native Americans changed between 1607 and 1732?**

A. the English and Native American both got control over more land

B. the English and Native American both lost control over more land

C. the English lost control over land while the Native Americans got more land

D. the English got control over more land while the Native Americans lost land

Checks for Understanding

1. **Which of the following best describes how the land controlled by Native Americans changed between 1607 and 1732?**

A. the English and Native American both got control over more land

B. the English and Native American both lost control over more land

C. the English lost control over land while the Native Americans got more land

D. the English got control over more land while the Native Americans lost land

Checks for Understanding

2. Which of the following BEST describes what happened to Native American lands between 1607 and 1732?

A. Native Americans started to farm lands

B. Native Americans started hunting and fishing

C. England created new colonies in America

D. England won a war against Native Americans

Checks for Understanding

2. Which of the following BEST describes what happened to Native American lands between 1607 and 1732?

A. Native Americans started to farm lands

B. Native Americans started hunting and fishing

C. England created new colonies in America

D. England won a war against Native Americans

Checks for Understanding

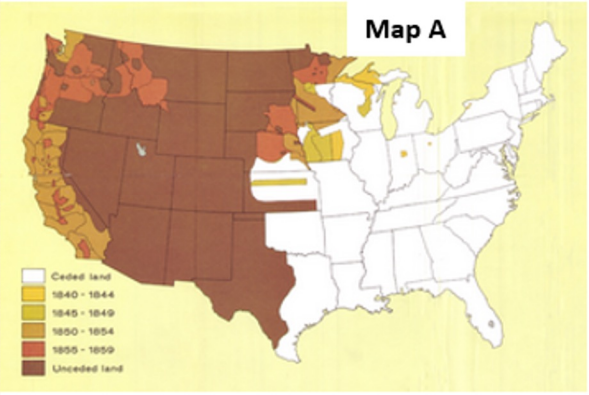

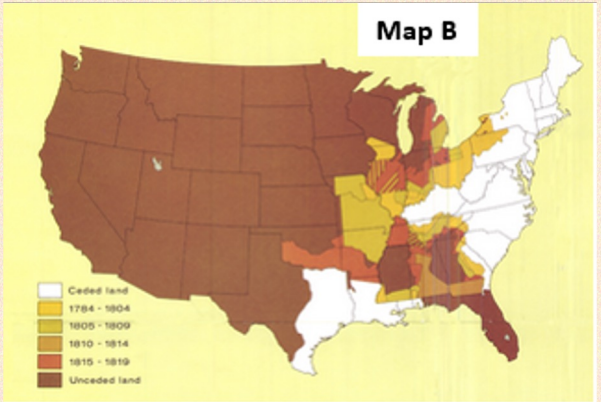

The maps below show areas of land controlled by Native Americans

3. Which map shows what the map would have looked like when Europeans first settled in the area that became Delaware?

A. Map A
B. Map B

Checks for Understanding

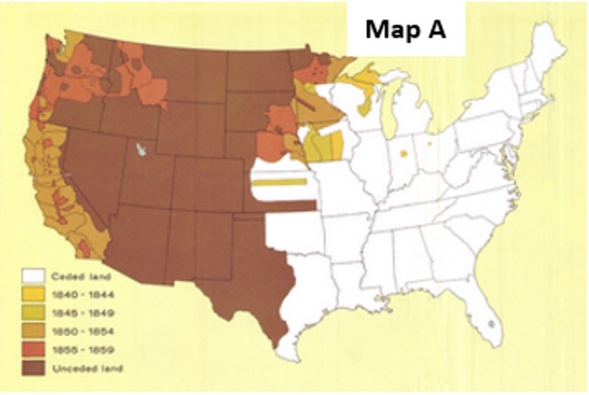

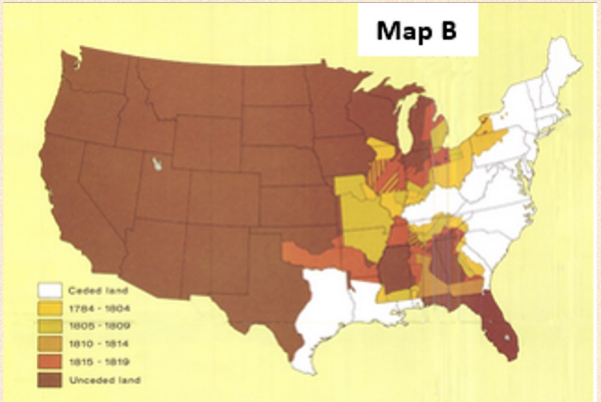

The maps below show areas of land controlled by Native Americans

3. Which map shows what the map would have looked like when Europeans first settled in the area that became Delaware?

A. Map A
B. Map B

Checks for Understanding

4. Place a check next to <u>three</u> of the following statements that MOST LIKELY describe how Native Americans felt about the changes to the map of America over time.

_____ they became proud
_____ they became angry
_____ they became sad
_____ they became happy
_____ they became disappointed

Checks for Understanding

4. Place a check next to <u>three</u> of the following statements that MOST LIKELY describe how Native Americans felt about the changes to the map of America over time.

_____ they became proud
_✓_ they became angry
_✓_ they became sad
_____ they became happy
_✓_ they became disappointed