A

Name _____

1. Make a bar graph.

Reptiles at the Zoo

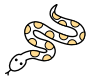 Snakes	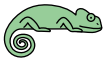 Lizards	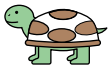 Turtles	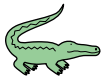 Alligators
13	11	7	8

_____

_____

_____

_____

_____

0 _____ _____ _____ _____ _____ _____ _____ _____ _____ _____ _____ _____ _____

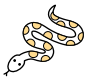 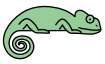

2.

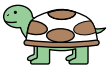

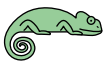

How many more snakes than lizards are at the zoo? _____

3. How many fewer turtles than lizards are at the zoo? _____

© Great Minds PBC